CHUKA 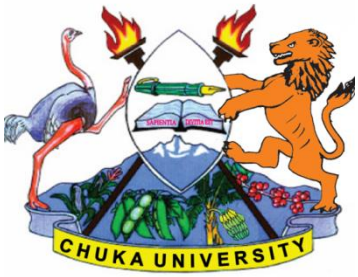 UNIVERSITY

UNIVERSITY EXAMINATIONS

EXAMINATION FOR THE AWARD OF DEGREE OF BACHELOR OF SCIENCE IN ELECTRICAL AND ELECTRONIC ENGINEERING

EENG 272: CONTROL SYSTEM I

STREAMS: **TIME: 2 HOURS**

DAY/DATE: WEDNESDAY 08/04/2020 **2.30 P.M. – 4.30 P.M.**

INSTRUCTIONS:

- **Answer ALL questions.**
- **Do not write on the question paper.**

QUESTION ONE 30 MARKS

a) What is a Control System? (2 marks)

b) Find the transfer function represented by (4marks)

c)

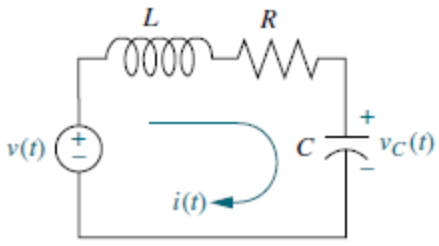

Find the transfer function relating the capacitor voltage, $V_C(s)$ to the input voltage, $V(s)$ in Figure below. (4marks)

d. State two advantages of a frequency domain (2 marks)

e. Define state variable (2 marks)

f. Define poles of a transfer function in time domain (2 marks)

g. Define stability in control system (2 marks)

h. State three Advantages of Root Locus Technique (3 marks)

i. What is a root locus? (2 marks)

j. State five advantages of an open loop control system. (4 marks)

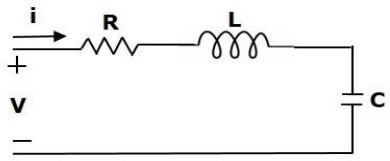

k. Show mesh equation for the below circuit for electrical analogous (3 marks)

QUESTION TWO 20 MARKS

a. Given the following differential equation, solve for y (t) if all initial conditions are zero. Use the Laplace transform. (16 marks)

$$\frac{d^2y}{dt^2} + 12\frac{dy}{dt} + 32y = 32u(t)$$

b. What are some of Effects of the Addition of an Observer to State Feedback (4 marks)

QUESTION THREE 20 MARKS

a. Explain FIVE basic requirement of good control system. (10 marks)
b. Differentiate between Open Loop and Closed Loop. (10 marks)

QUESTION FOUR 20 MARKS

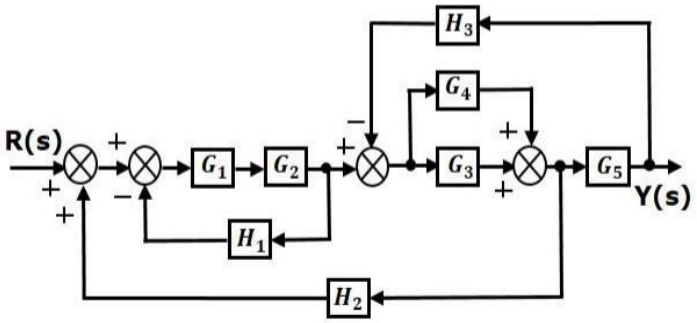

Use block diagram reduction rule to solve the following diagram. (20 marks)
